THINK IIT THINK

VMC Vidyamandir Classes SINCE 1986

# SAMPLE PAPERS

## VIN IT

Vidyamandir Intellect National Incentive Test

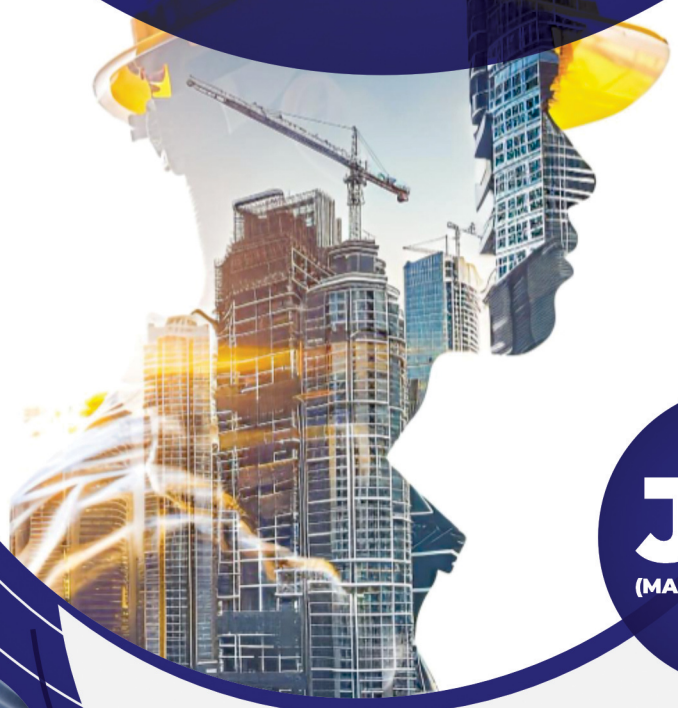

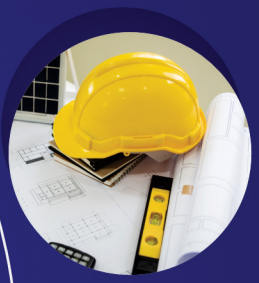

## JEE

(MAIN & ADVANCED)

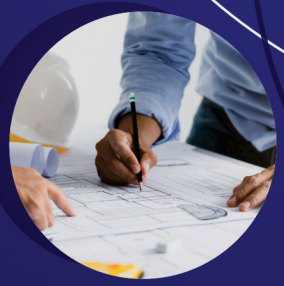

*For* Students

Currently In **Class 10th**

2 Year Program

**Head Office:** Aggarwal Corporate Heights, 1st Floor, Netaji Subhash Place, Opp. Wazirpur Depot, Pitampura, Delhi.

www.vidyamandir.com vidyamandirclasses instagram.com/vmc_learning facebook.com/VmcLearning twitter.com/VmcLearning blog.vidyamandir.com

VMC Vidyamandir Classes SINCE 1986

IIT JEE | MEDICAL | FOUNDATION

**CODE A**

# Sample Paper – 2 Year JEE Program

## Vidyamandir Intellect National Incentive Test

**Duration: 2.5 Hrs** **Maximum Marks: 230**

**For Students Currently in Class 10th (Stream: Engineering)**

**PAPER SCHEME:**

- The paper contains **45** Objective Type Questions divided into four sections: **Section - I, Section – II, Section - III** and **Section - IV**
- **Section I** contains **5 Multiple Choice Questions (1-5)** based on **Mental Aptitude**. Each question has 4 choices (A), (B), (C) and (D), out of which **ONLY ONE CHOICE is correct**.
- **Section II** contains **10 Multiple Choice Questions (6-15)** based on **Science**. Each question has 4 choices (A), (B), (C) and (D), out of which **ONLY ONE CHOICE is correct**.
- **Section III** contains **20 Multiple Choice Questions (16-35)** based on **Mathematics**. Each question has 4 choices (A), (B), (C) and (D), out of which **ONLY ONE CHOICE is correct**.
- **Section IV** contains **10 Numerical Value Type Questions (1-10).** The answer to each of these questions ranges from 0 to 99.

**MARKING SCHEME:**

- **Section I**: For each question, **4 marks** will be awarded for correct answer and **–1 negative marking** for incorrect answer.
- **Section II & III**: For each question, **5 marks** will be awarded for correct answer and **–1 negative marking** for incorrect answer.
- **Section IV:** For each question, **6 marks** will be awarded for correct answer and **No negative marking** for incorrect answer.

**GENERAL INSTRUCTIONS:**

- For answering a question, an **ANSWER SHEET (OMR SHEET)** is provided separately. Please fill your **Name, Roll Number, Seat ID, Date of Birth** and the **PAPER CODE** properly in the space provided in the **ANSWER SHEET.** IT IS YOUR OWN RESPONSIBILITY TO FILL THE OMR SHEET CORRECTLY.
- A blank space has been provided on each page for rough work.
- Violating the examination room discipline will immediately lead to the cancellation of your paper and no excuses will be entertained.
- No one will be permitted to leave the examination hall before the end of the test.
- **Please submit both the question paper and the answer sheet to the invigilator before leaving the examination hall.**

**SUGGESTIONS:**

- *Before starting the paper, spend 2-2.5 minutes to check whether all the pages are in order and report any issue to the invigilator immediately.*
- Try to attempt the Sections in their respective order.
- Do not get stuck on a particular question for more than 2-2.5 minutes. Move on to a new question as there are 45 questions to solve.

## SECTION - I [MENTAL APTITUDE]

**Direction for (1 – 2)**

Some groups of letters are given, all of which except one, share a common similarly while one is different. Choose the odd one out.

**1.** Choose the odd one out.

**(A)** HSRI **(B)** MVUN **(C)** OLKP **(D)** PJQX

**2.** Choose the odd one out.

**(A)** YDWB **(B)** TKRI **(C)** QNOM **(D)** HLFJ

**3.** ABCDEFGHIJLKLMNOPQRSTUVWXYZ

If 1st half of the English alphabet is written in backward order, then what will be the 7th letter to the left the 10th letter from your right?

**(A)** C **(B)** E **(C)** D **(D)** J

**4.** One morning Udai and Vishal were talking to each other face to face at a crossing. If Vishal's shadow was exactly to the left of Udai, which direction was Udai facing?

**(A)** East **(B)** West **(C)** North **(D)** South

**5.** If – means $\div$, + means $\times$, $\div$ means $-$, $\times$ means + , then which of the following is correct?

**(A)** $36-12\times6\div3+4=60$ **(B)** $52\div4+5\times15-3=37$

**(C)** $36\times4-12+5\div3=420$ **(D)** $43\times7+5+4-8=25$

## SECTION - II [SCIENCE]

**6.** The rate of change of displacement is called:

**(A)** Momentum **(B)** Speed **(C)** Velocity **(D)** Acceleration

**7.** The SI unit of momentum is:

**(A)** Newton **(B)** Newton - Second **(C)** Dyne **(D)** Dyne - Second

**8.** When unbalanced forces act on a body, the body?

**(A)** Must move with uniform velocity **(B)** Must remain at rest

**(C)** Must experience acceleration **(D)** Must move in a curved path

**9.** Work done is always:

**(A)** Scalar quantity **(B)** Vector quantity **(C)** Positive **(D)** Negative

**10.** The unit of relative density is:

**(A)** $g\,cm^{-3}$ **(B)** $kg\,m^{-3}$ **(C)** $kgF\,m^{-3}$ **(D)** No unit

**11.** When magnesium ribbon is burnt in air, the ash formed is:

**(A)** White **(B)** Green **(C)** Yellow **(D)** Black

**12.** Baking powder contains sodium hydrogen carbonate &

**(A)** Tartaric acid **(B)** Washing soda **(C)** Calcium chloride **(D)** Acetic acid

**13.** $Cu + HCl(aq) \rightarrow$

**(A)** React vigorously **(B)** No reaction
**(C)** React moderately **(D)** React slowly

**14.** How many moles of hydroxyl ion present in a sample of 3 moles of aluminium hydroxide?

**(A)** 1 mole **(B)** 3 moles **(C)** 6 moles **(D)** 9 moles

**15.** Which of the following shows the electronic configuration of $Ca^{2+}$ ?

**(A)** He **(B)** Ne **(C)** Ar **(D)** $F^-$

## SECTION - III [MATHEMATICS]

**16.** If $x, x+2$ and $x+4$ are positive prime numbers then $10x$ is equal to:

**(A)** 30 **(B)** 50 **(C)** 70 **(D)** Can have many values

**17.** Select the correct order:

**(A)** $\frac{7}{8} < \frac{15}{16} < \frac{9}{10} < \frac{39}{40}$ **(B)** $\frac{7}{8} < \frac{39}{40} < \frac{9}{10} < \frac{15}{16}$

**(C)** $\frac{7}{8} < \frac{9}{10} < \frac{15}{16} < \frac{39}{40}$ **(D)** $\frac{7}{8} < \frac{9}{10} < \frac{39}{40} < \frac{15}{16}$

**18.** $2^{x+3} - 2^x = 56$ then $(x+5) =$

**(A)** 3 **(B)** 8 **(C)** 7 **(D)** 10

**19.** A person sells a T.V. at Rs. 10000 making a profit of 25% and a fridge at Rs. 20000 making a loss of 20%, then overall.

**(A)** Profit is Rs. 3000 **(B)** Loss is Rs. 5000
**(C)** Loss is Rs. 3000 **(D)** Profit is Rs. 5000

**20.** A successive discount of 70% and 20% is equal to an overall discount of:

**(A)** 90% **(B)** 24% **(C)** 74% **(D)** 76%

**21.** If $(x-1)$ divides $ax^2 + x + 3$ completely then '$a$' is equal to:

**(A)** 4 **(B)** –4 **(C)** 3 **(D)** –3

**22.** If $x + y - 1 = 0$ and $\alpha x + 2\beta y - 3 = 0$ represent coincident lines then $6(\alpha + \beta)$ is equal to:

**(A)** 18 **(B)** 54 **(C)** 27 **(D)** 9

**23.** The sum of interior angles of a hexagon is equal to:

**(A)** 1080° **(B)** 540° **(C)** 360° **(D)** None of these

**24.** Select the incorrect statement for two congruent triangles.

**(A)** Areas are equal **(B)** Corresponding altitudes are not equal
**(C)** Corresponding angles are equal **(D)** Corresponding medians are equal

**25.**

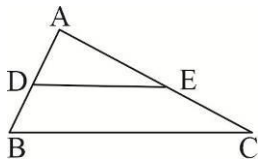

D and E are mid points of sides AB and AC respectively as $(DECB) = 6A$ then $ar(ABC)$ is equal to:

**(A)** 8A **(B)** 12A **(C)** 10A **(D)** 9A

**26.** The length of the altitudes from a vertex of the parallelogram to the other two sides are 10 and 12. If the parallelogram has a perimeter of 176, find the area.

**(A)** 240 **(B)** 600 **(C)** 300 **(D)** 480

**27.**

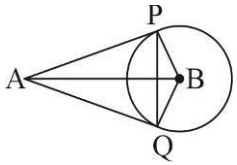

AP and AQ are tangents to a circle and 'B' is the centre. $\angle PAB = 30°$ then $\angle QPB$ is equal to:

**(A)** 60° **(B)** 45° **(C)** 30° **(D)** 15°

**28.** Sides of a triangle are 13, 14 and 15 then altitude on side of length 13 is equal to:

**(A)** $\frac{168}{13}$ **(B)** $\frac{84}{13}$ **(C)** 7 **(D)** $\frac{126}{13}$

**29.** Sphere and cylinder have equal curved surface areas and equal heights then ratio of radii is equal to:

**(A)** 1:1 **(B)** 2:1 **(C)** 1:2 **(D)** 1:4

**30.** The volume of a cube is V and diagonal is '*d*' then:

**(A)** $d^3 = 27V$ **(B)** $d^3 = 9\sqrt{3}V$ **(C)** $d^3 = 6\sqrt{3}V$ **(D)** $d^3 = 3\sqrt{3}V$

**31.** The average of five numbers is 10, one of them is doubled then average is 12.4. The number which was doubled is equal to:

**(A)** 10 **(B)** 12 **(C)** 14 **(D)** 8

**32.** $\sin\theta + \cos\theta = \sqrt{2}$ then $\tan\theta$ is equal to: $[0° < \theta < 90°]$

**(A)** $\sqrt{3}$ **(B)** $\frac{1}{\sqrt{3}}$ **(C)** 1 **(D)** None of these

**33.** A bag has 3 red balls and *x* blue balls. The probability of getting blue ball is $\frac{3}{4}$ then '*x*' is equal to:

**(A)** 3 **(B)** 6 **(C)** 9 **(D)** None of these

**34.** Which of the following statements must be true for a kite?

**(A)** Diagonals bisect each other **(B)** Diagonals are perpendicular to each other

**(C)** Each pair of adjacents sides are equal **(D)** Both pair of opposite sides are equal

**35.** The distance of line $6x + 8y = 10$ from origin is equal to:

**(A)** 2 **(B)** 1 **(C)** 3 **(D)** 4

**SPACE FOR ROUGH WORK**

Vidyamandir Classes SINCE 1986 IITJEE | MEDICAL | FOUNDATION

## SECTION - IV [NUMERICAL VALUE TYPE QUESTION]

**This Section contains 10 Integer-Type Questions. Each question has an integer answer between 0 and 99. Enter the correct Numerical Value.**

**1.** Let $P(x)=x^4+ax^3+bx^2+cx+d$ . $P(1)=1, P(2)=2, P(3)=3$ and $P(4)=4$ then $P(5)$ is equal to:

**2.** If $a$, $b$ and $c$ are positive numbers such that $x^3-6x^2-37x-30=(x+a)(x+b)(x-c)$ then value of $a+b+c$ is equal to:

**3.** The value of $\sqrt{20+\sqrt{20+\sqrt{20+...}}}$ is equal to:

**4.** If $5\le x\le 10$ then the value of $\sqrt{x+3-4\sqrt{x-1}}+\sqrt{x+8-6\sqrt{x-1}}$ is equal to:

**5.**

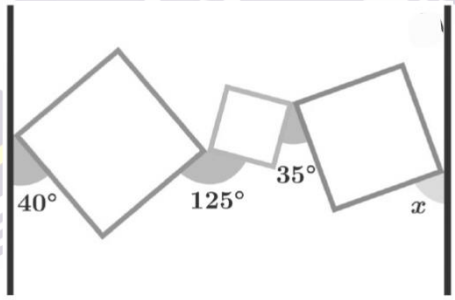

As shown in the diagram above, there lie 3 squares between 2 parallel lines such that each pair (line, square) or (square, square) just meet at a vertex. Find the measure of angle $x$ in degrees.

**6.** The perimeter and area of an isosceles triangle are 50 cm and 60 cm$^2$. If equal sides of triangle are smaller than the third side then largest side of triangle is equal to: (all sides of triangle are integers)

**7.**

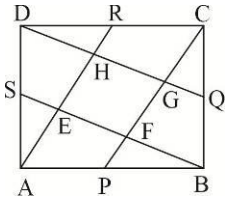

ABCD is a square of side length 20 $m$. P, Q, R and S are mid points of sides of ABCD as shown. Joining PC, QD, RA and SB we get a new quadrilateral EFGH, then the area of EFGH is equal to:

**8.** If $\frac{\sin^4 x}{3}+\frac{\cos^4 x}{2}=\frac{1}{5}$ then $6(\operatorname{cosec}^2 x+\sec^2 x)$ is equal to:

**9.**

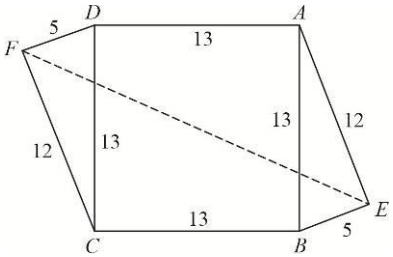

ABCD is a square with AB = 13. Points E and F are exterior to ABCD such that BE = DF = 5 and AE = CF = 12. If the length EF can be represented as $a\sqrt{b}$, where $a$ and $b$ are positive integers and $b$ is not divisible by the square of any prime, then find $ab$.

**10.**

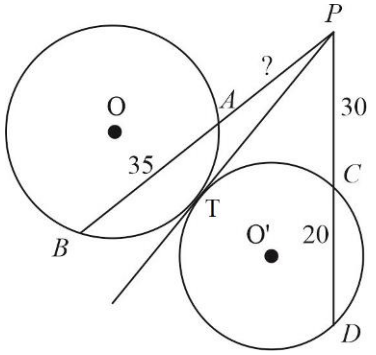

In the diagram, line segment PT is tangent to both circle O and circle O'. Given the following three lengths: $AB = 35, PC = 30, CD = 20$, what is $PA$?

**SPACE FOR ROUGH WORK**

VMC Vidyamandir Classes SINCE 1986
IIT JEE | MEDICAL | FOUNDATION

**End of VIQ | 2 Year [IITJEE]**

| 2 Year JEE Sample Paper \| Answer Key | | | | | | | |
|---|---|---|---|---|---|---|---|
| **Code - A** | **Code - A Answer Key** | **Code A Difficulty** | **Code-A Subject** | **Code-A Topic** | **Code-A Skill** | **Code-A +ve marks** | **Code-A -ve marks** |
| **1** | D | Medium | Mental Aptitude | Verbal Classification | Application | 4 | 1 |
| **2** | C | Difficult | Mental Aptitude | Classification | Application | 4 | 1 |
| **3** | C | Medium | Mental Aptitude | Coding Decoding | Application | 4 | 1 |
| **4** | C | Medium | Mental Aptitude | Analytical Reasoning | Conceptual | 4 | 1 |
| **5** | B | Medium | Mental Aptitude | Arithmetical Reasoning | Calculation | 4 | 1 |
| **6** | C | Easy | Science | Motion | Conceptual | 5 | 1 |
| **7** | B | Easy | Science | Force and Laws of Motion | Conceptual | 5 | 1 |
| **8** | C | Easy | Science | Force and Laws of Motion | Conceptual | 5 | 1 |
| **9** | A | Easy | Science | Work Power Energy | Conceptual | 5 | 1 |
| **10** | D | Easy | Science | Gravitation | Conceptual | 5 | 1 |
| **11** | A | Easy | Science | Chemical Reaction and Equations | Memory Based | 5 | 1 |
| **12** | A | Easy | Science | Acids, Bases and Salts | Memory Based | 5 | 1 |
| **13** | B | Easy | Science | Metals and Non-Metals | Memory Based | 5 | 1 |
| **14** | D | Easy | Science | Acids, Bases and Salts | Conceptual | 5 | 1 |
| **15** | C | Easy | Science | Structure of Atom | Application | 5 | 1 |
| **16** | A | Easy | Maths | Real Numbers | Application | 5 | 1 |
| **17** | C | Easy | Maths | Rational Numbers | Calculation | 5 | 1 |
| **18** | B | Easy | Maths | Number System | Conceptual | 5 | 1 |
| **19** | C | Medium | Maths | Profit and Loss | Calculation | 5 | 1 |
| **20** | D | Easy | Maths | Percentage | Calculation | 5 | 1 |
| **21** | B | Easy | Maths | Polynomials | Application | 5 | 1 |
| **22** | C | Easy | Maths | Liner Equations in two variables | Conceptual | 5 | 1 |
| **23** | D | Easy | Maths | Lines and Angles | Memory Based | 5 | 1 |
| **24** | B | Easy | Maths | Triangles | Memory Based | 5 | 1 |
| **25** | A | Medium | Maths | Quadrilaterals | Application | 5 | 1 |
| **26** | D | Easy | Maths | Parallelogram | Application | 5 | 1 |
| **27** | C | Easy | Maths | Circles | Application | 5 | 1 |
| **28** | A | Easy | Maths | Heron's Formula | Application | 5 | 1 |
| **29** | A | Easy | Maths | Surface Areas | Conceptual | 5 | 1 |
| **30** | D | Medium | Maths | Volumes | Conceptual | 5 | 1 |
| **31** | B | Easy | Maths | Statistics | Calculation | 5 | 1 |
| **32** | C | Medium | Maths | Trigonometry | Application | 5 | 1 |
| **33** | C | Easy | Maths | Probability | Application | 5 | 1 |
| **34** | B | Easy | Maths | Quadrilaterals | Memory Based | 5 | 1 |
| **35** | B | Easy | Maths | Linear Equations | Application | 5 | 1 |
| **1** | 29 | Difficult | Maths | Polynomials | Conceptual | 6 | 0 |
| **2** | 14 | Medium | Maths | Polynomials | Calculation | 6 | 0 |
| **3** | 05 | Easy | Maths | Number System | Conceptual | 6 | 0 |
| **4** | 01 | Difficult | Maths | Number System | Application | 6 | 0 |
| **5** | 70 | Difficult | Maths | Lines and Angles | Conceptual | 6 | 0 |
| **6** | 24 | Difficult | Maths | Herons Formula | Calculation | 6 | 0 |
| **7** | 80 | Difficult | Maths | Quadrilaterals | Application | 6 | 0 |
| **8** | 25 | Medium | Maths | Trigonometry | Application | 6 | 0 |
| **9** | 34 | Difficult | Maths | Trigonometry | Application | 6 | 0 |
| **10** | 25 | Easy | Maths | Circles | Conceptual | 6 | 0 |

# VMC CENTRES ACROSS INDIA

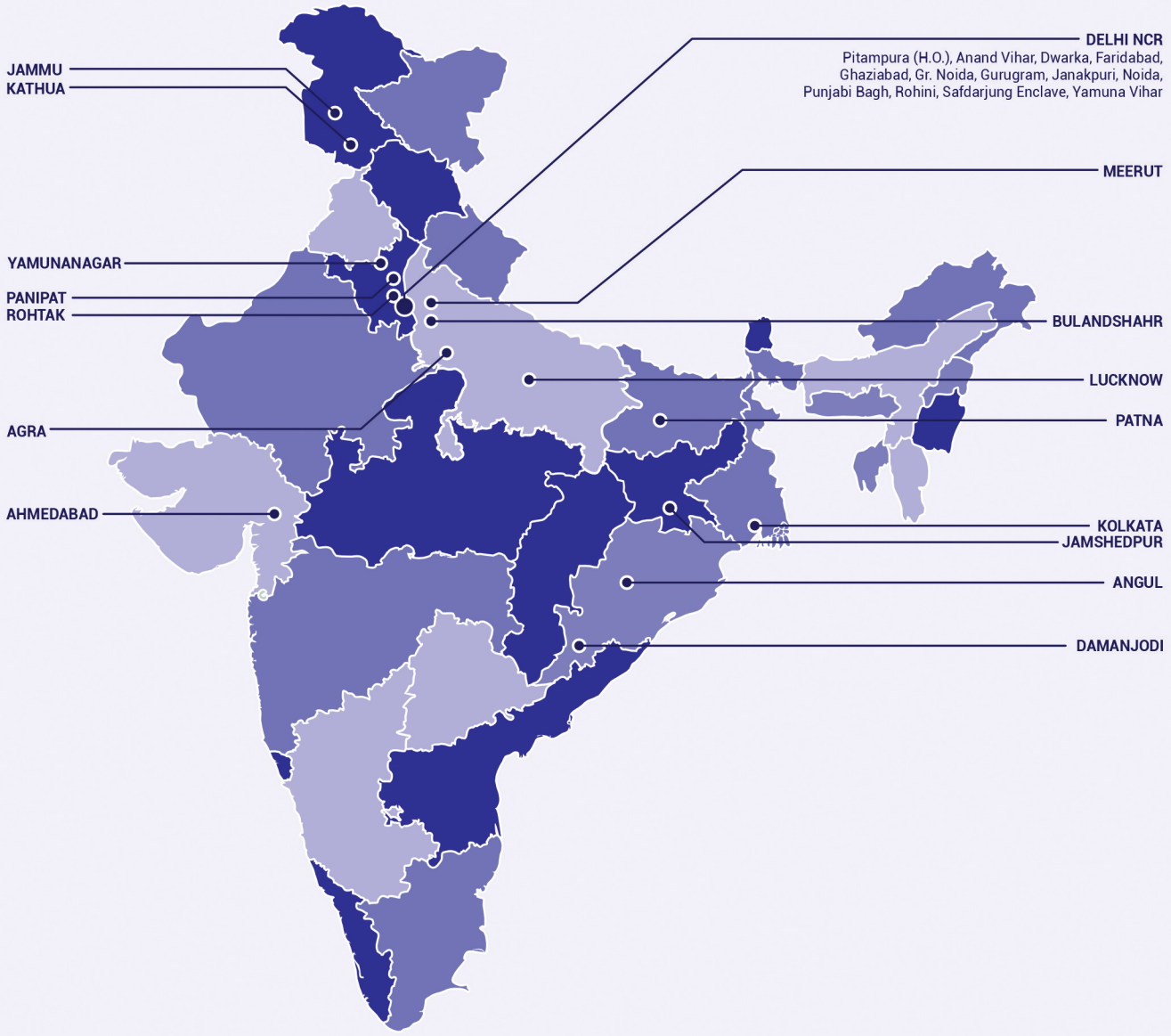


**Head Office:** Aggarwal Corporate Heights,
1st Floor, Netaji Subhash Place,
Opp. Wazirpur Depot, Pitampura, Delhi.
**Ph.:** (011) 45221191 - 93

www.vidyamandir.com

THINK IIT THINK

VMC Vidyamandir Classes SINCE 1986

vidyamandirclasses instagram.com/vmc_learning facebook.com/VmcLearning twitter.com/VmcLearning blog.vidyamandir.com